NAME _____ DATE _____

QUESTIONS ON LOGICAL THINKING

Solve the problem by understanding and thinking.

iv) If 10 boys and 10 girls newly admitted then how many total boys and total girls of all?

a) Explain using words pictures or numbers?

SOLUTION:

Boys	Girls
310	220

b) How many number of pupils of all in the school?

SOLUTION:

310 + 220 = _____ + _____

= _____

= 500 + 30

= _____

= ___ hundreds + ___ tens

edubuzzkids.com © 2015. All Rights Reserved.